Tally Chart

Name:_____ Date:_____

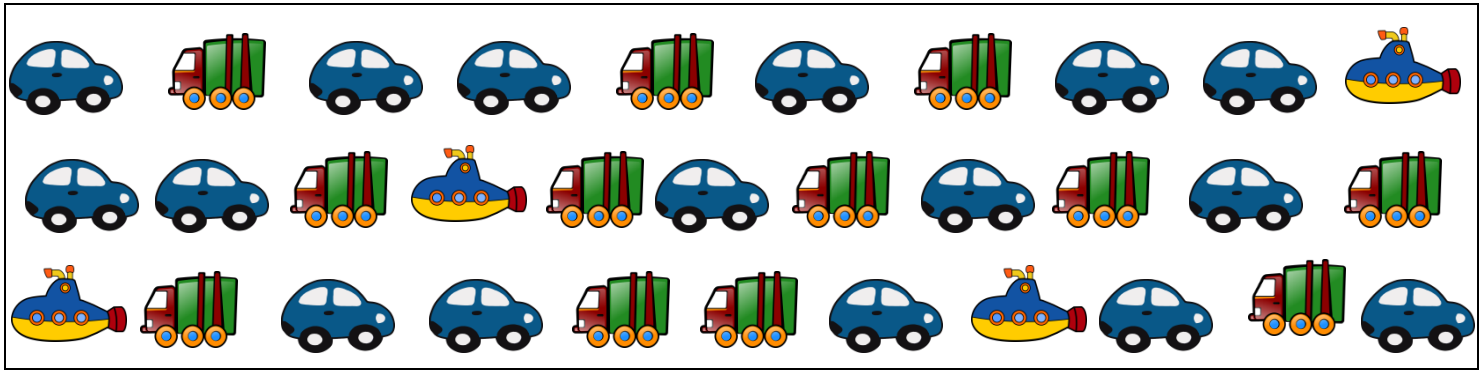

Count the pictures to make the tally chart, complete the graph and write the answers using the tally chart.

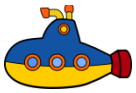	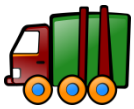	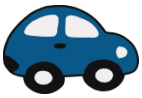

20			
16			
12			
8			
4			
	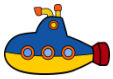	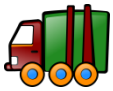	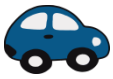

1) Add number of toy cars sold and number of toy vans sold. What's the difference between that total and the number of toy cars sold?

2) How many of the 3 toys were sold altogether?

3) Name the toys sold by Anna.

4) If Anna sold 4 less toy cars than the triple the toy vans. Now what is the difference between the number of toy planes sold and the number of cars sold?

Tally Chart

Name:_____ Date:_____

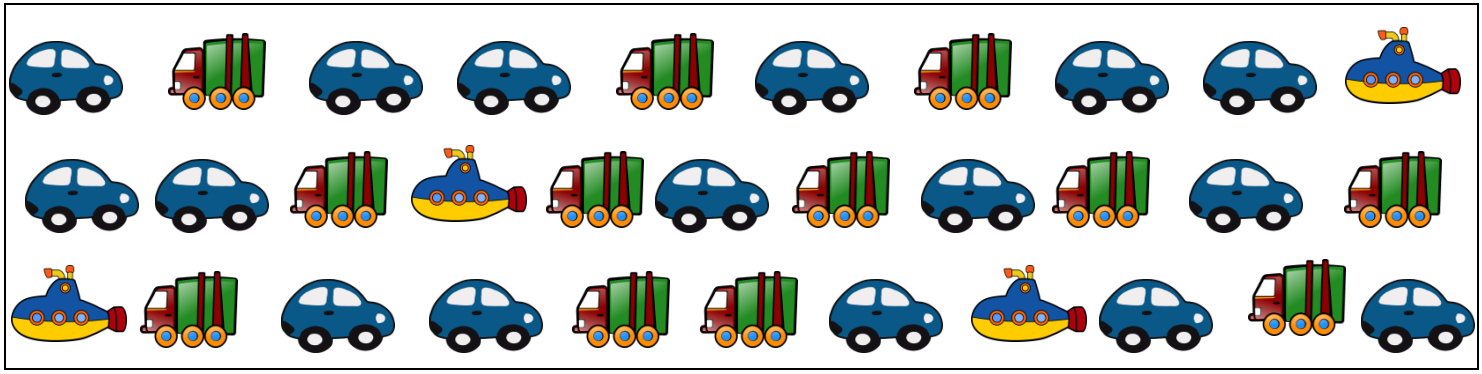

Count the pictures to make the tally chart, complete the graph and write the answers using the tally chart.

IIII	~~IIII~~ ~~IIII~~ II	~~IIII~~ ~~IIII~~ ~~IIII~~ I

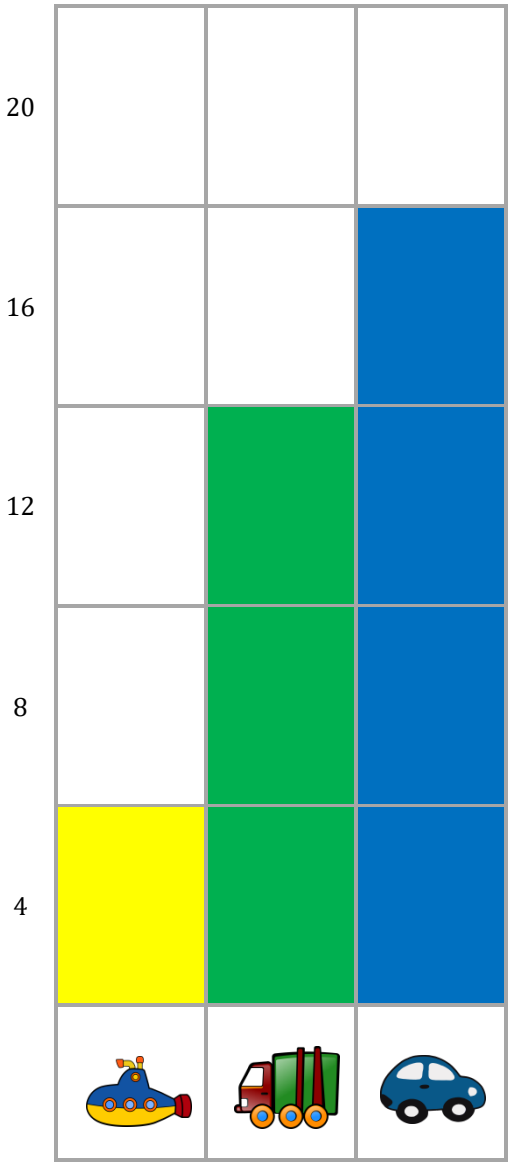

1) Add number of toy cars sold and number of toy vans sold. What's the difference between that total and the number of toy cars sold?

   12

2) How many of the 3 toys were sold altogether?

   32

3) Name the toys sold by Anna.

   Plane, Van and Car

4) If Anna sold 4 less toy cars than the triple the toy vans. Now what is the difference between the number of toy planes sold and the number of cars sold?

   28