Tally Chart

Name:_____ Date:_____

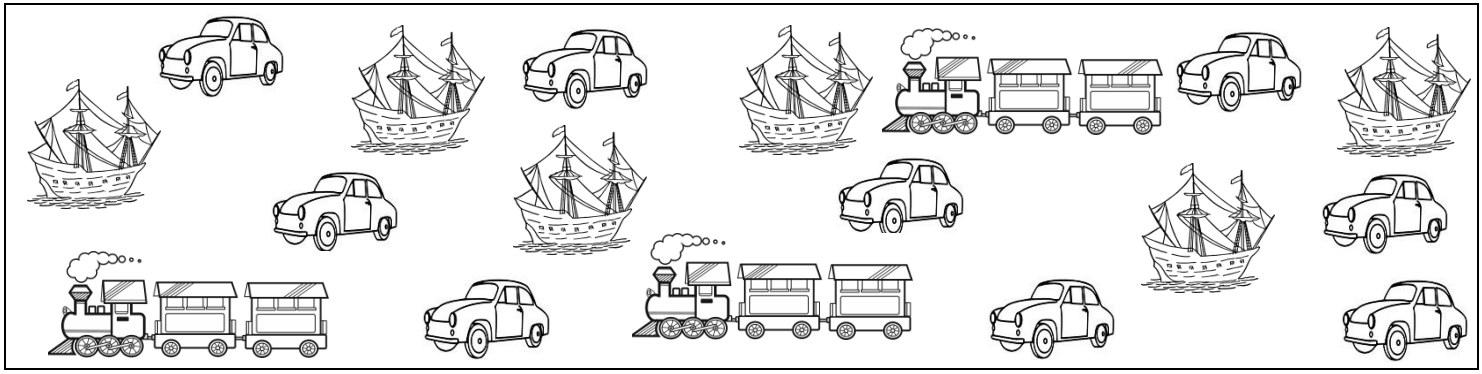

Count the pictures to make the tally chart, complete the graph and write the answers using the tally chart.

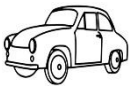	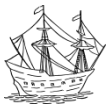	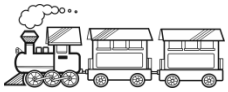

15			
12			
9			
6			
3			
	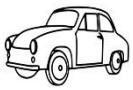	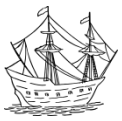	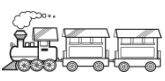

1) How many ships and cars are there?

2) Which vehicle has more wheels?

3) How many vehicles without wheels are there in total?

4) How many fewer trains are there than cars?

Tally Chart

Name:_____ Date:_____

Count the pictures to make the tally chart, complete the graph and write the answers using the tally chart.

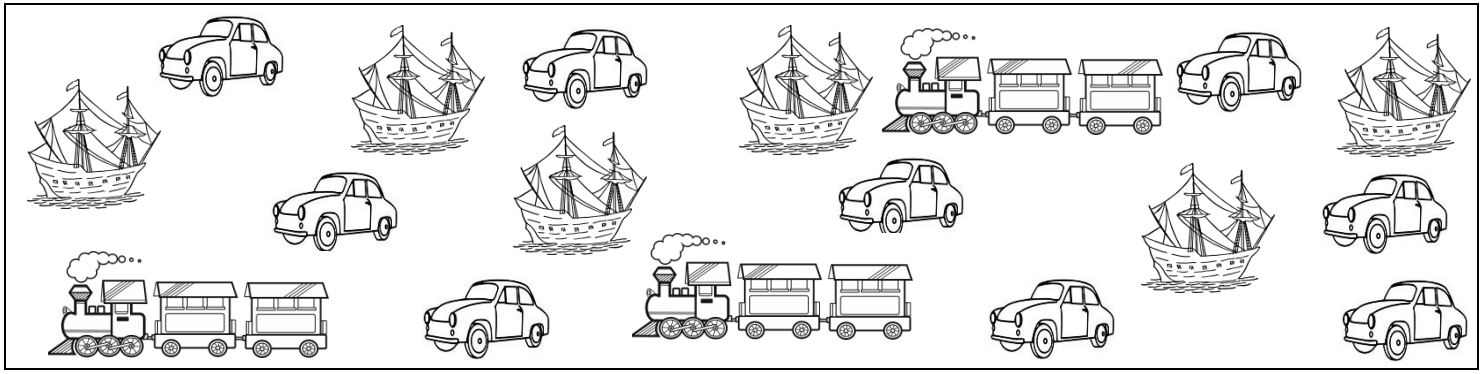

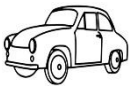	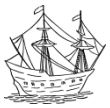	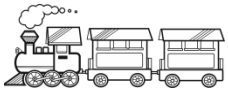
𝍸 ||||	𝍸 |	|||

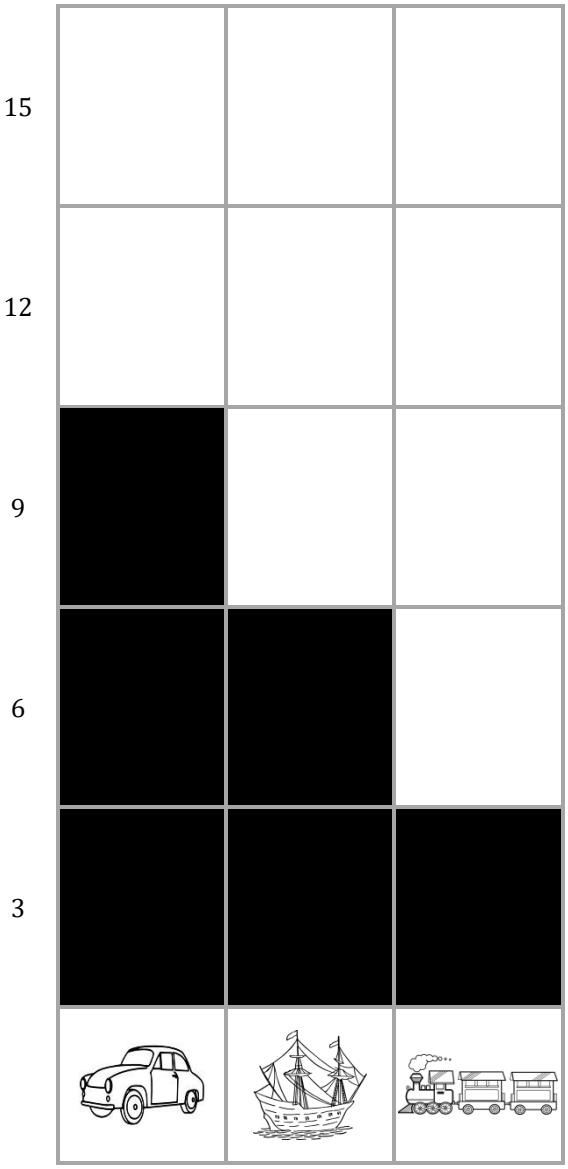

1) How many ships and cars are there?

   15

2) Which vehicle has more wheels?

   Train

3) How many vehicles without wheels are there in total?

   6

4) How many fewer trains are there than cars?

   6