Name:_____ Date:_____

Greater, lesser or equal

Count the pictures and use the correct sign (<, >, =)

1.

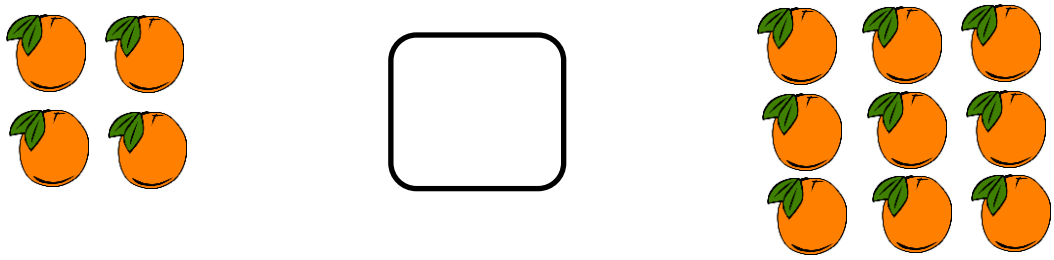

2.

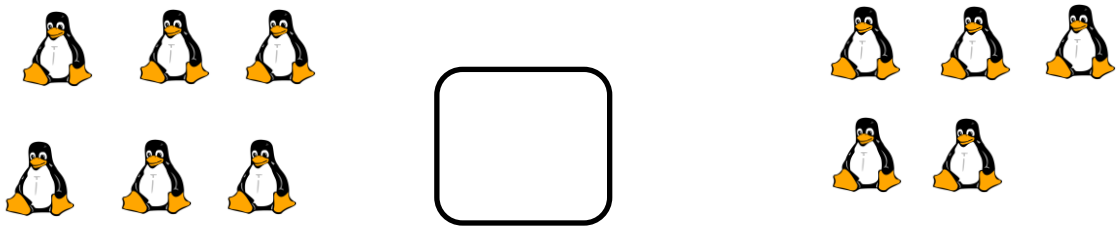

3.

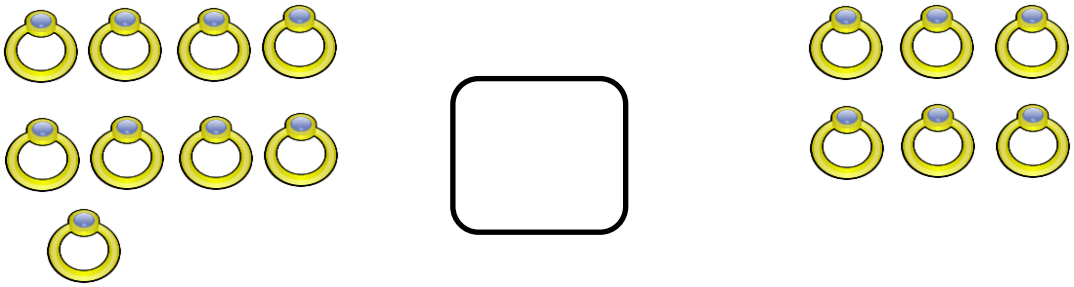

4.

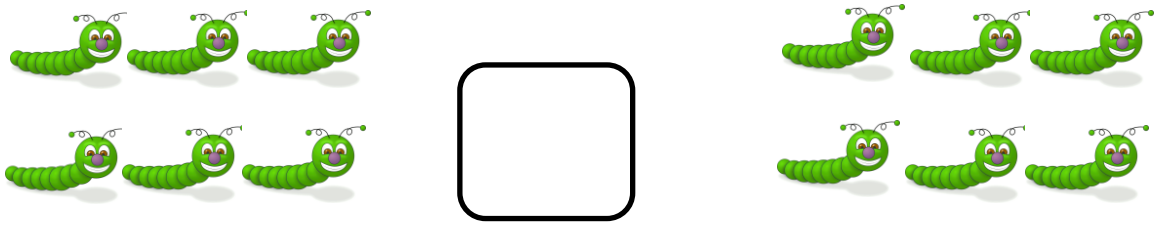

5.

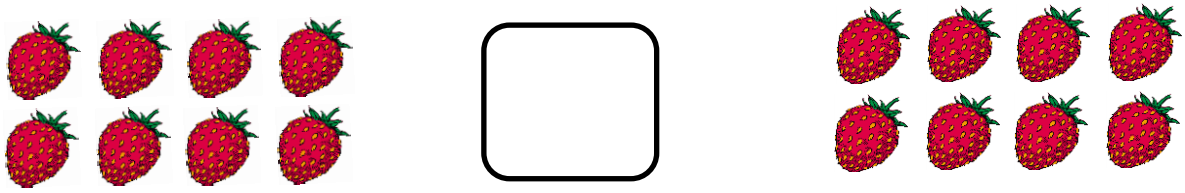

Name:_____ Date:_____

Greater, lesser or equal

Count the picture and use the correct sign (<, >, =)

1. 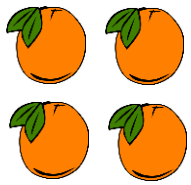 < 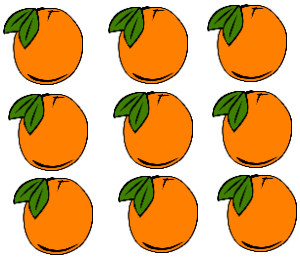

2. 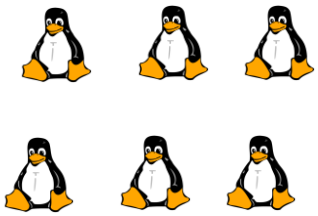 = 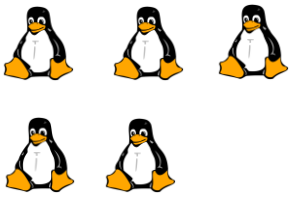

3. 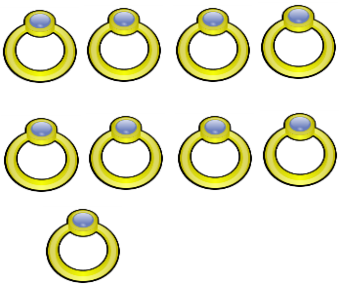 > 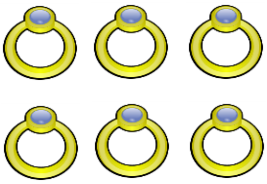

4. 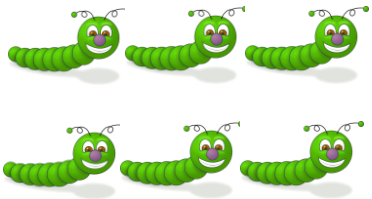 = 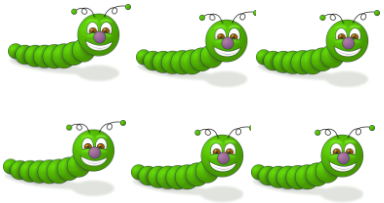

5. 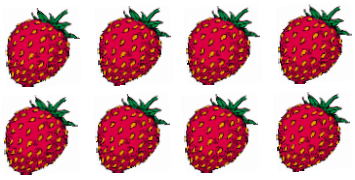 = 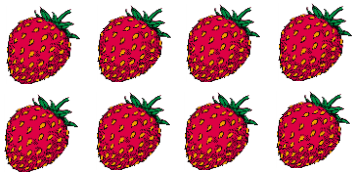