Name:_____ Date:_____

Greater, lesser or equal

Count the pictures and use the correct sign (<, >, =)

1. 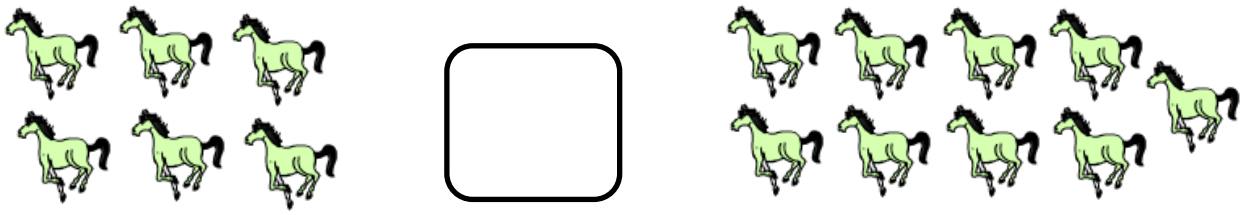

2. 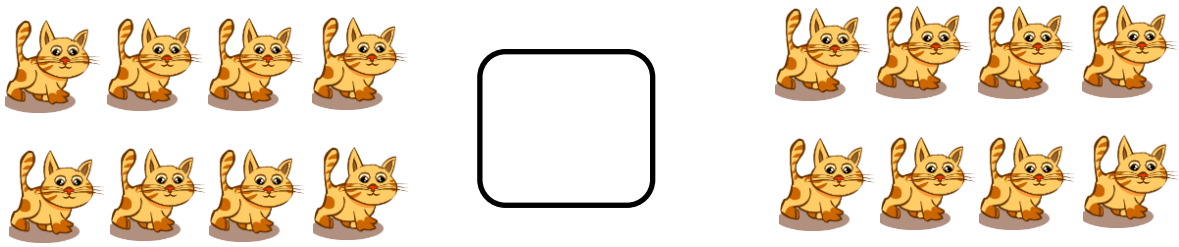

3. 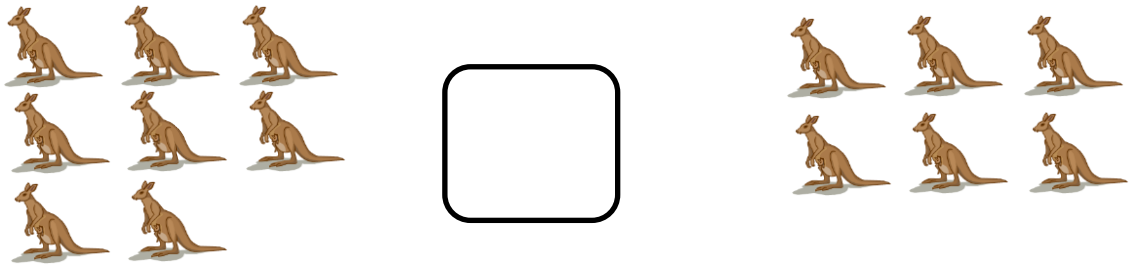

4. 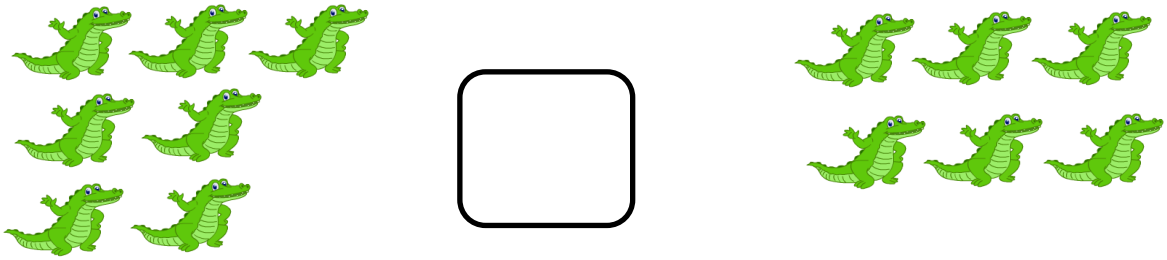

5. 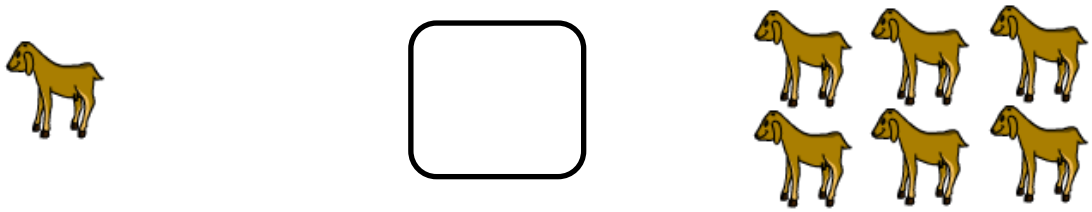

Name:_____ Date:_____

Greater, lesser or equal

Count the picture and use the correct sign (<, >, =)

1. 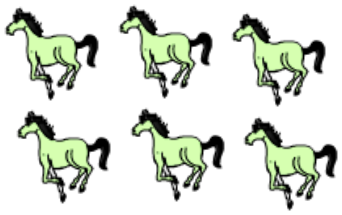 < 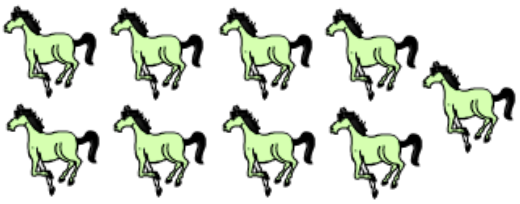

2. 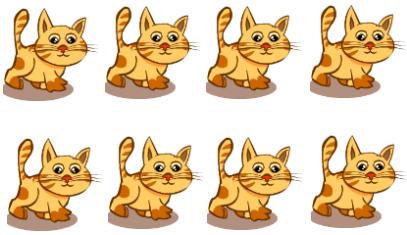 = 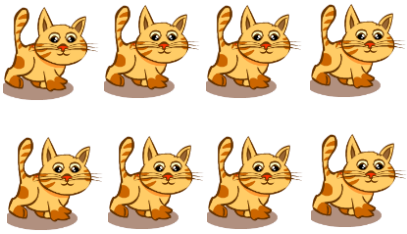

3. 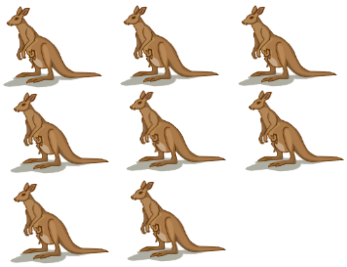 > 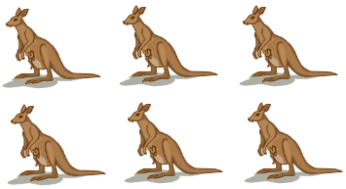

4. 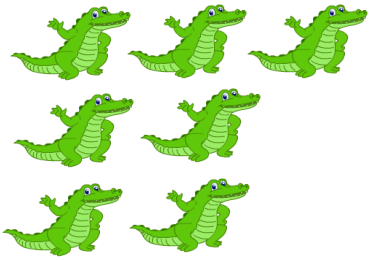 > 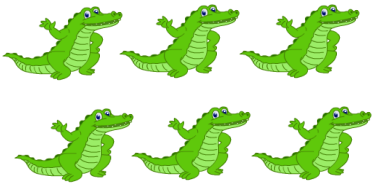

5. 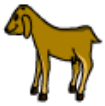 < 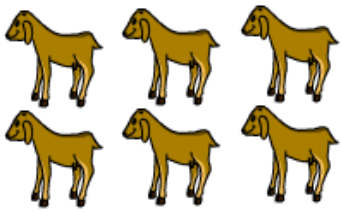