Name:_____ Date:_____

Count the pictures and circle the correct sign (<, >)

Greater Than Less Than Worksheet

1.

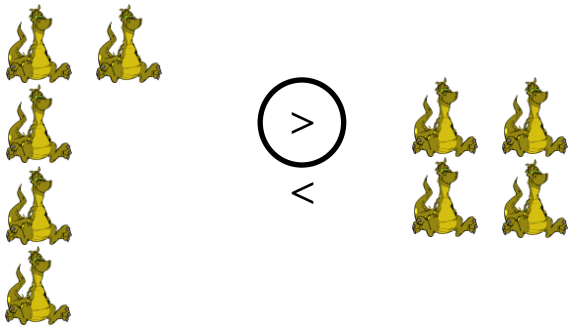

2.

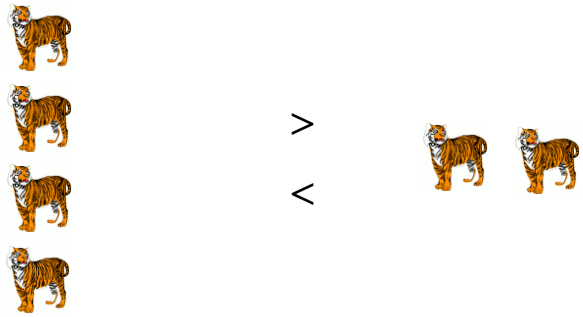

3.

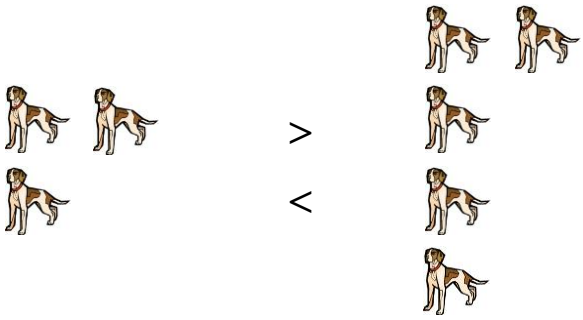

4.

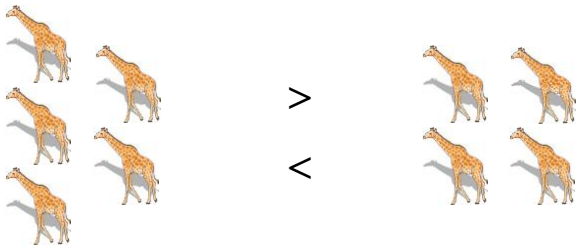

5.

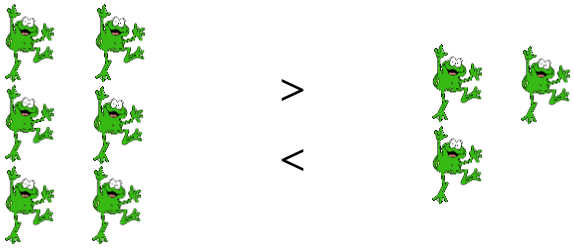

6.

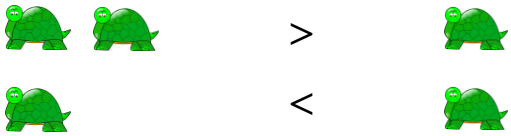

7.

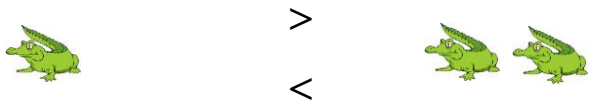

8.

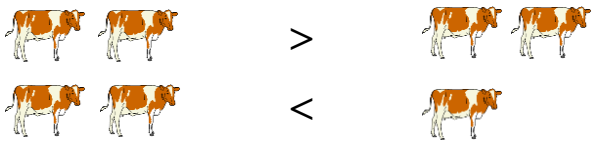

Name:_____ Date:_____

Count the pictures and circle the correct sign (<, >)

Greater Than Less Than Worksheet

1.

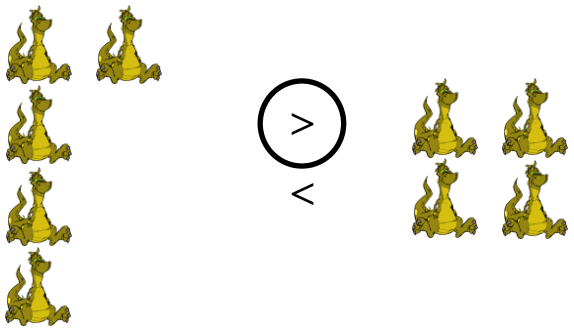

2.

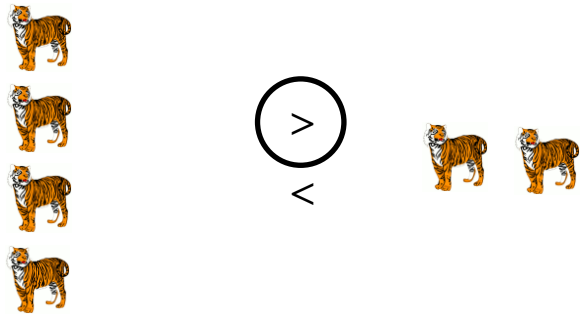

3.

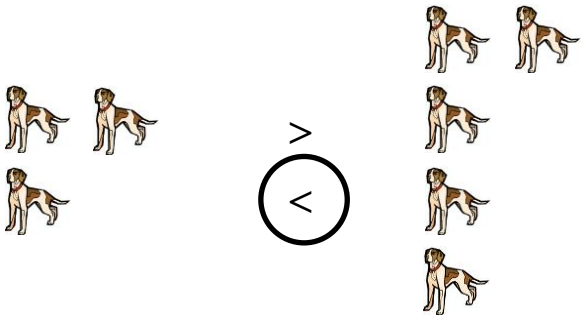

4.

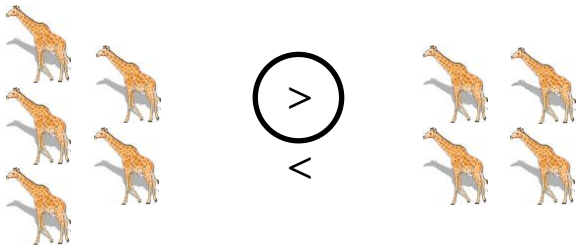

5.

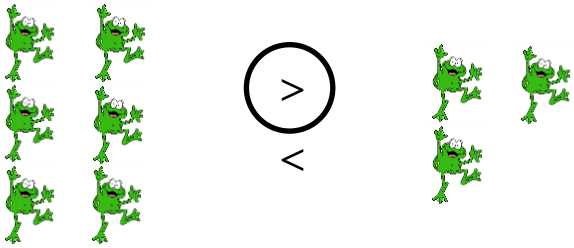

6.

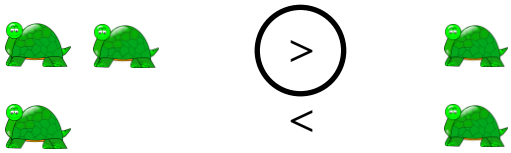

7.

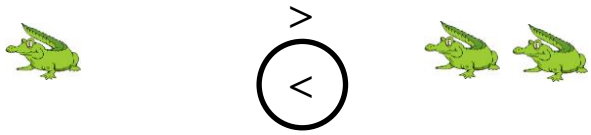

8.

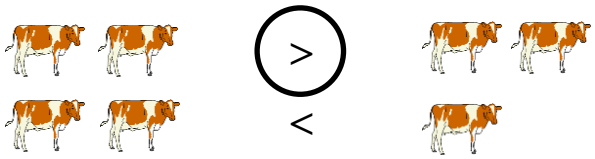